Solving 1-step word problems (Addition within 20)

Read the story sums. Fill in the correct numbers.

1

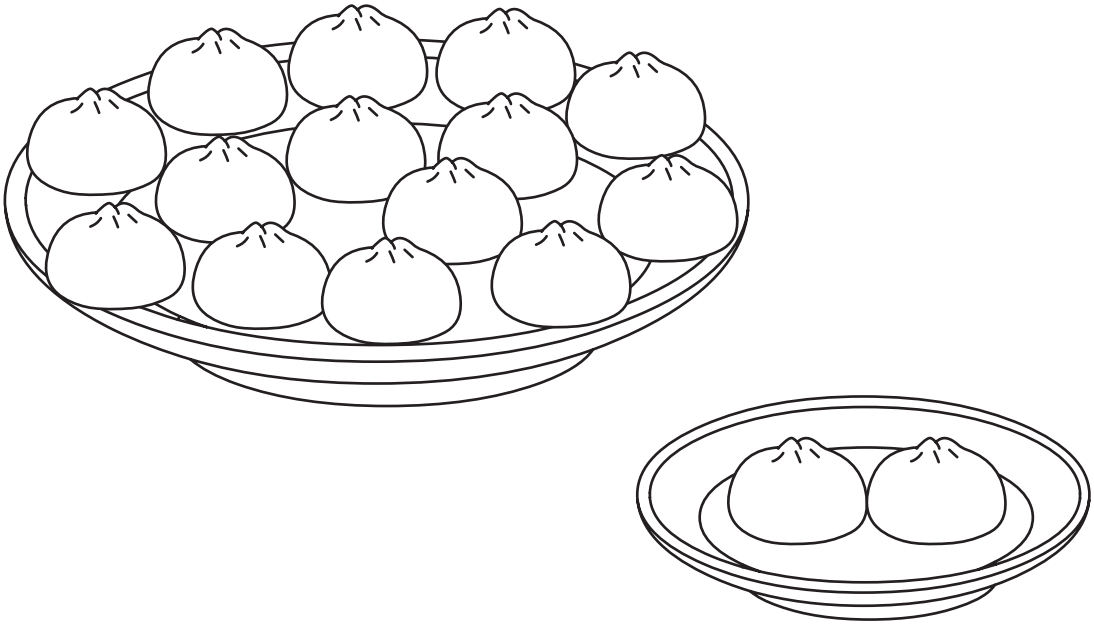

There are 14 buns on a plate.
There are 2 more buns on another plate.
How many buns are there altogether?

☐ + ☐ = ☐

There are _____ buns altogether.

© Singapore Asia Publishers Pte Ltd. All rights reserved.
Reproducible for home/classroom use only.
STRICTLY NOT FOR SALE.

2

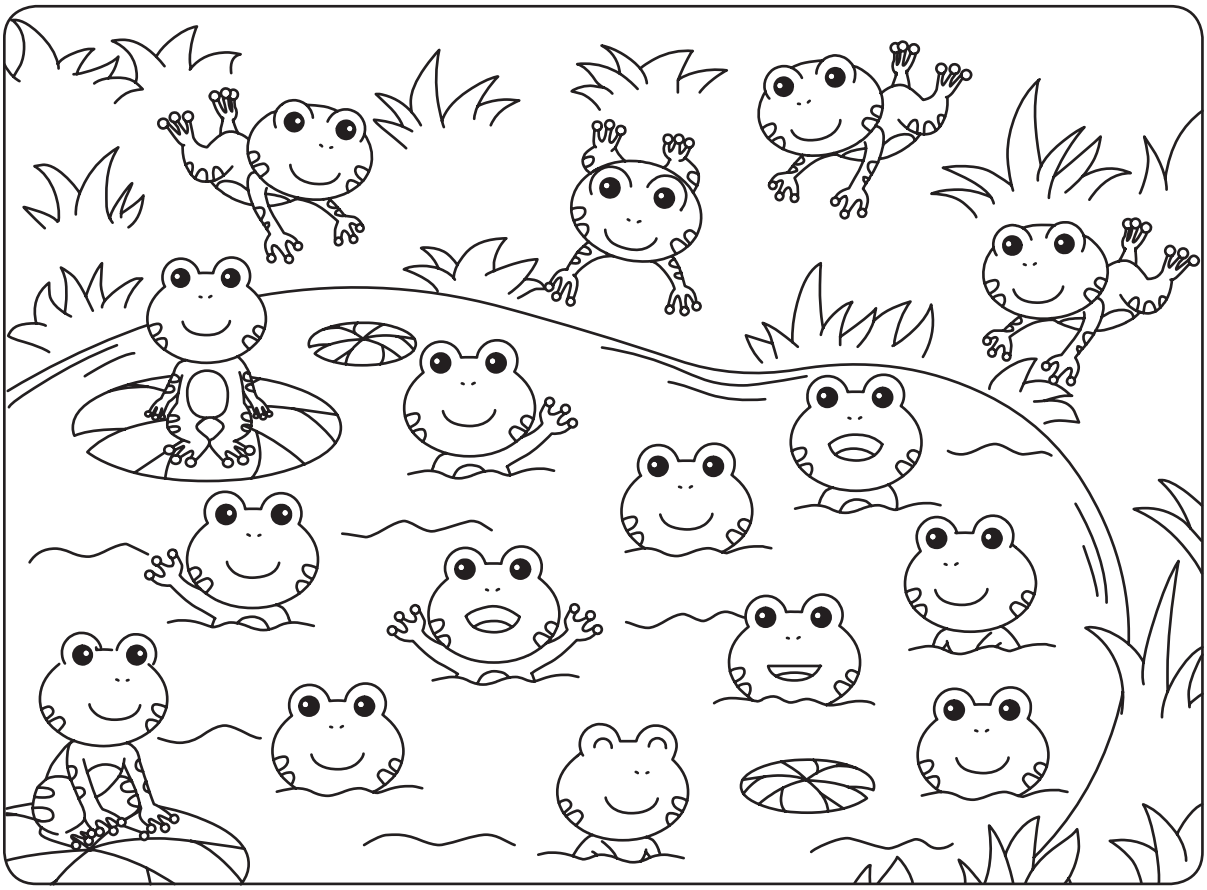

There are 12 frogs in the pond.
4 more frogs jump into the pond.
How many frogs are there altogether?

☐ + ☐ = ☐

There are _____ frogs altogether.

Conquer Pre-school Mathematics K2
© Singapore Asia Publishers Pte Ltd. All rights reserved.
Reproducible for home/classroom use only.
STRICTLY NOT FOR SALE.